Name _____

Enrichment
14-1

Henry's Shapes

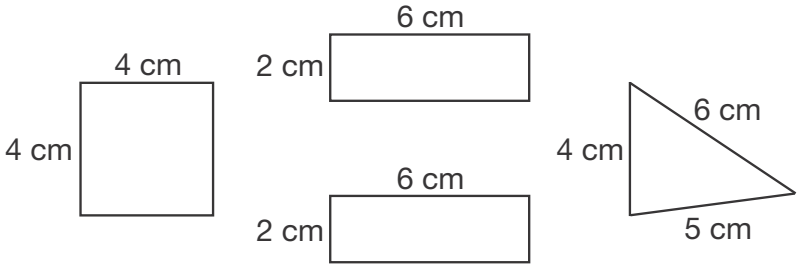

Henry uses these 4 blocks
to make two different shapes.

What is the distance around each shape?

1.

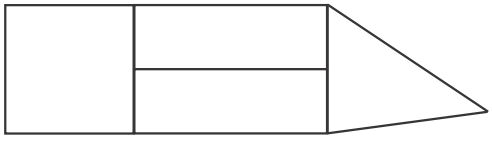

35 cm

2.

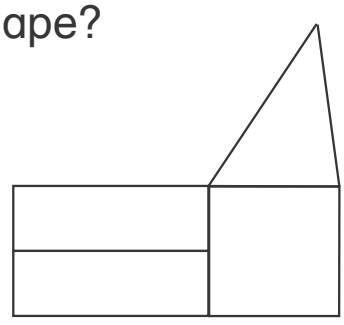

35 cm

3. Draw a shape using 3 of Henry's blocks.
Find the distance around your shape.

The distance around my shape is _____ cm.
Answers will vary.

Copyright © by Savvas Learning Company LLC. All Rights Reserved.